U8

Physics 12 Resistors in Series and Parallel Practice #1

Name: _____

1. Calculate the equivalent resistance of the resistors in series drawn below.

a) 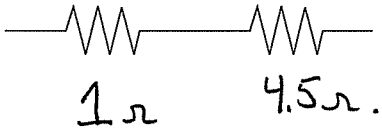

R_{TOTAL}= _____

b) 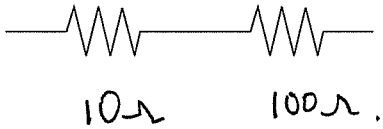

R_{TOTAL}= _____

c) 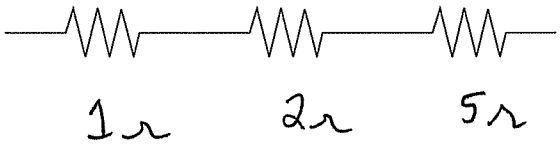

R_{TOTAL}= _____

d) 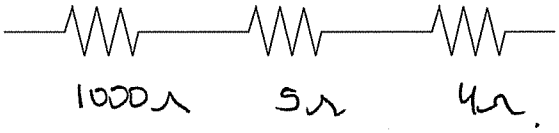

R_{TOTAL}= _____

e) 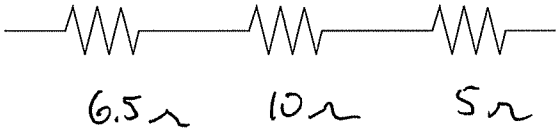

R_{TOTAL}= _____

2. Calculate the equivalent resistance of the resistors in parallel drawn below.

a)

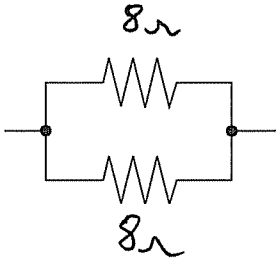

R_{TOTAL}= _____

b)

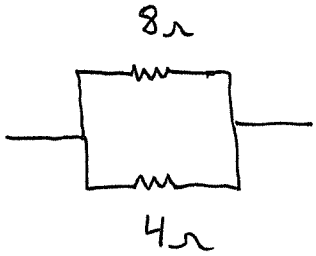

R_{TOTAL}= _____

c)

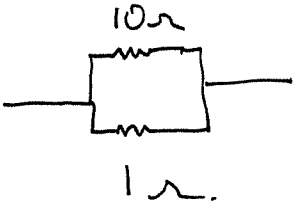

R_{TOTAL}= _____

d)

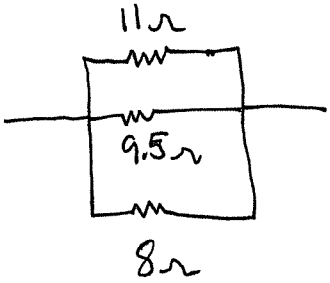

R_{TOTAL}= _____